Reading and Comparing Scales

In the context of capacity, weight, length and temperature.

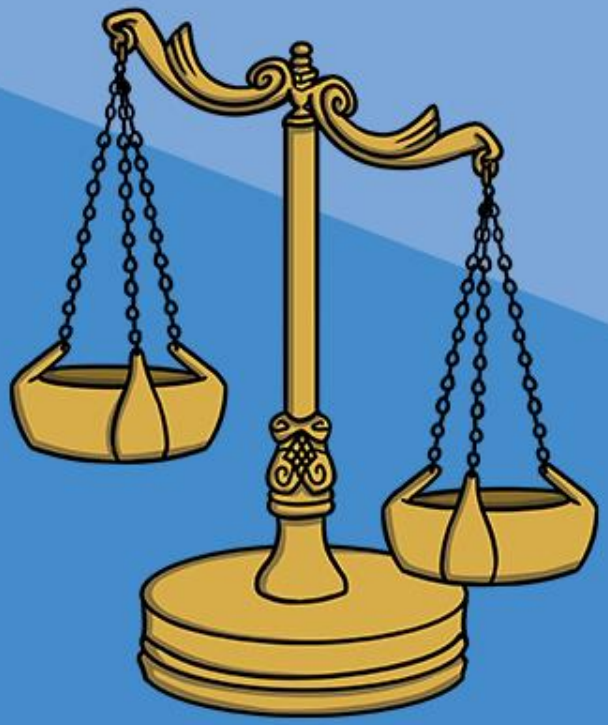

twinkl

twinkl Quality Standard Approved

Scales

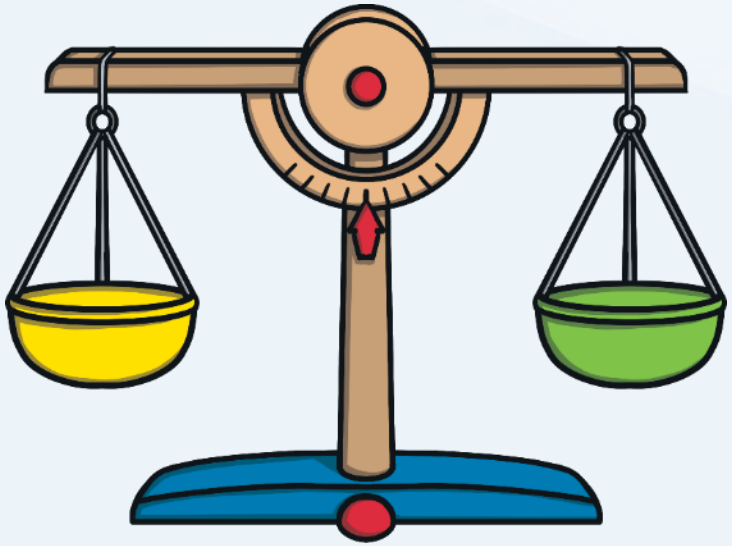

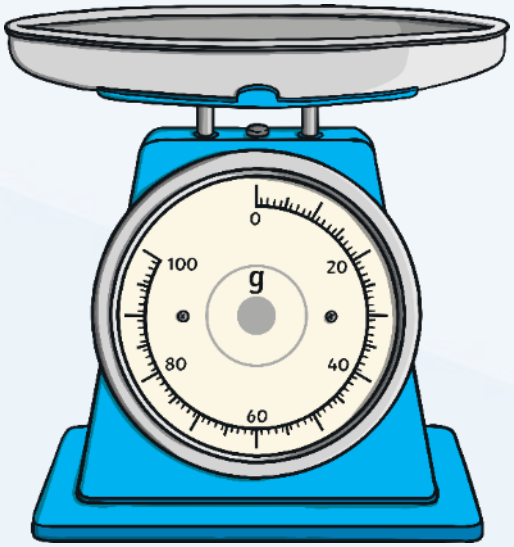

Where would you see a scale?

How many different places can you think of?

How many different types can you think of?

twinkl.com

Did You Think of All These?

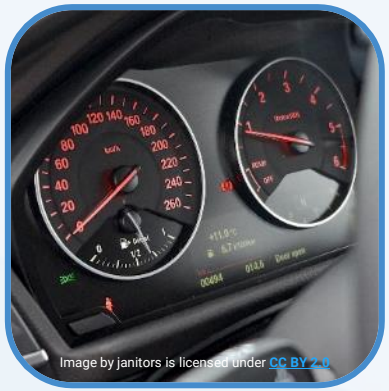

speedometer

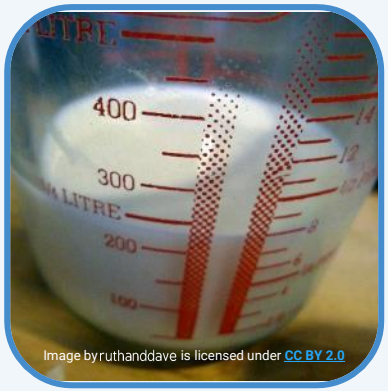

measuring jug

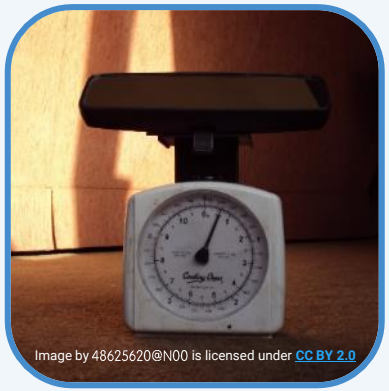

weighing scale

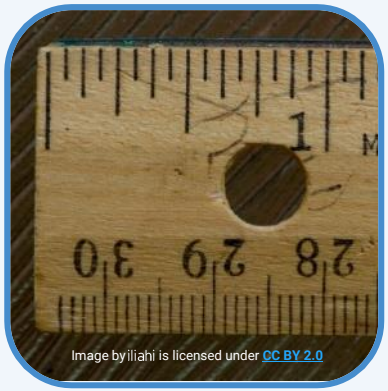

30cm ruler

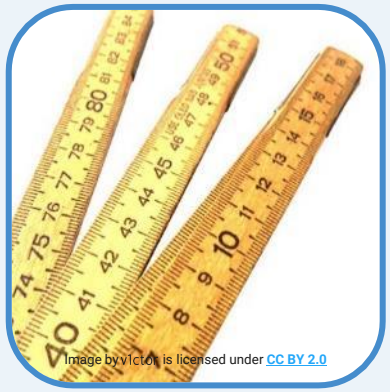

metre stick

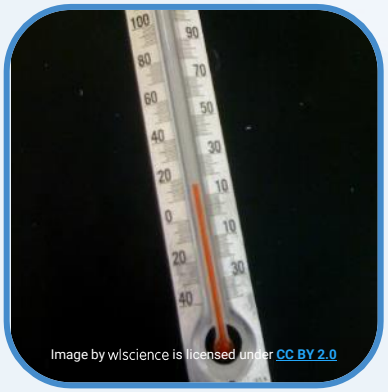

thermometer

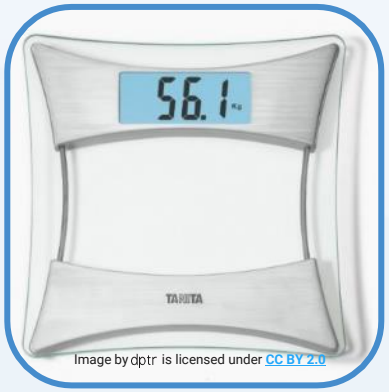

bathroom scale

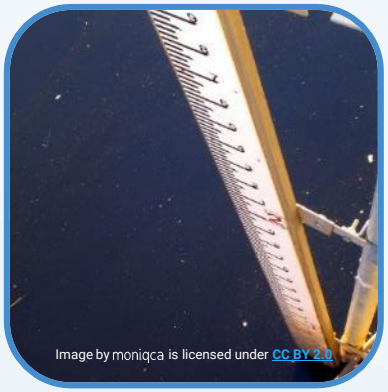

flood measurement

twinkl.com

Scales Can Be in a Straight Line

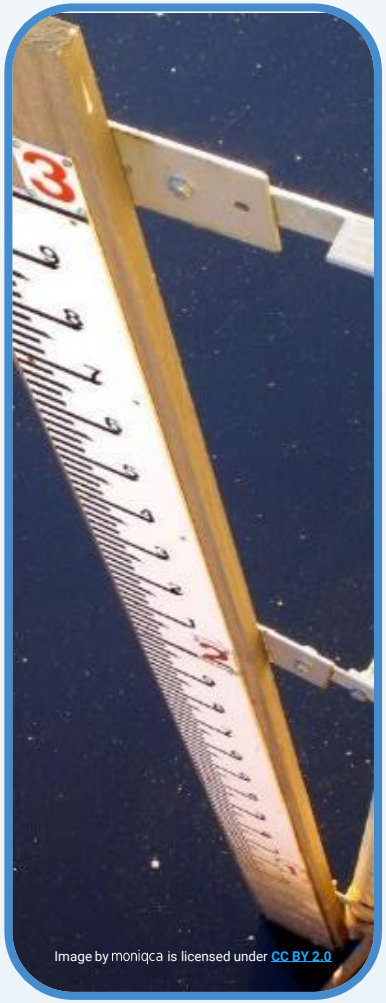

Image by moniqca is licensed under CC BY 2.0

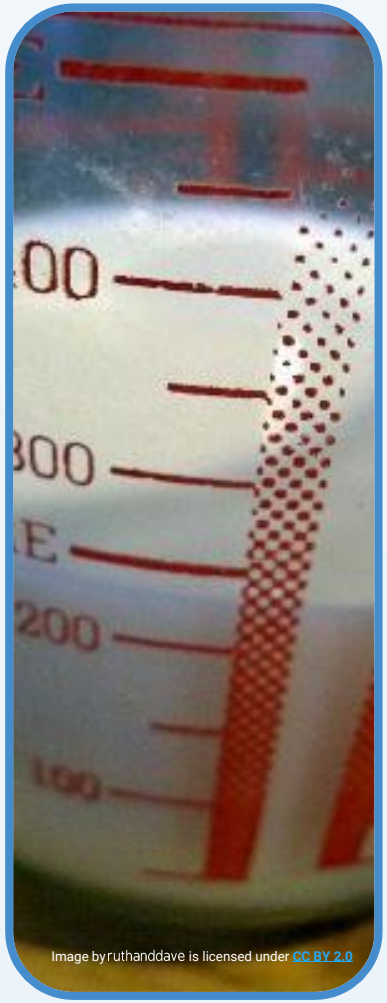

Image by ruthanddave is licensed under CC BY 2.0

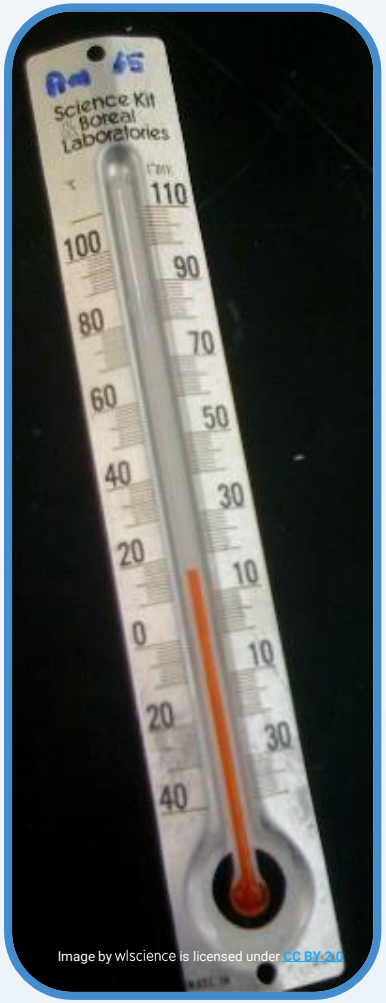

Image by wlscience is licensed under CC BY 2.0

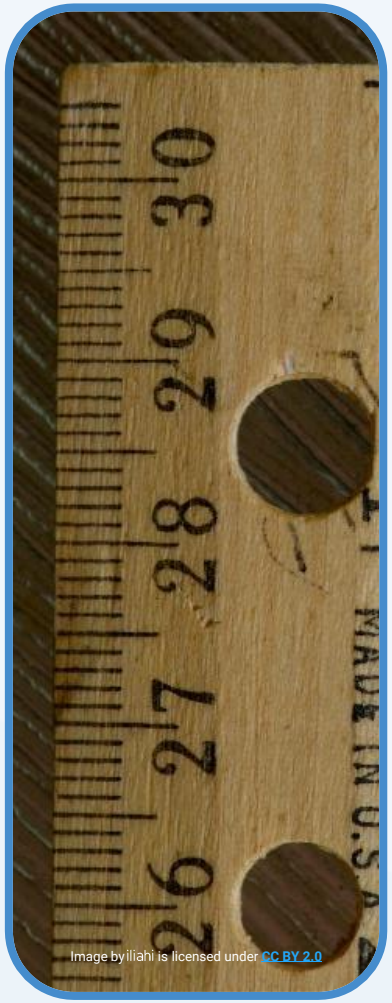

Image by iliahi is licensed under CC BY 2.0

twinkl.com

...or Circular

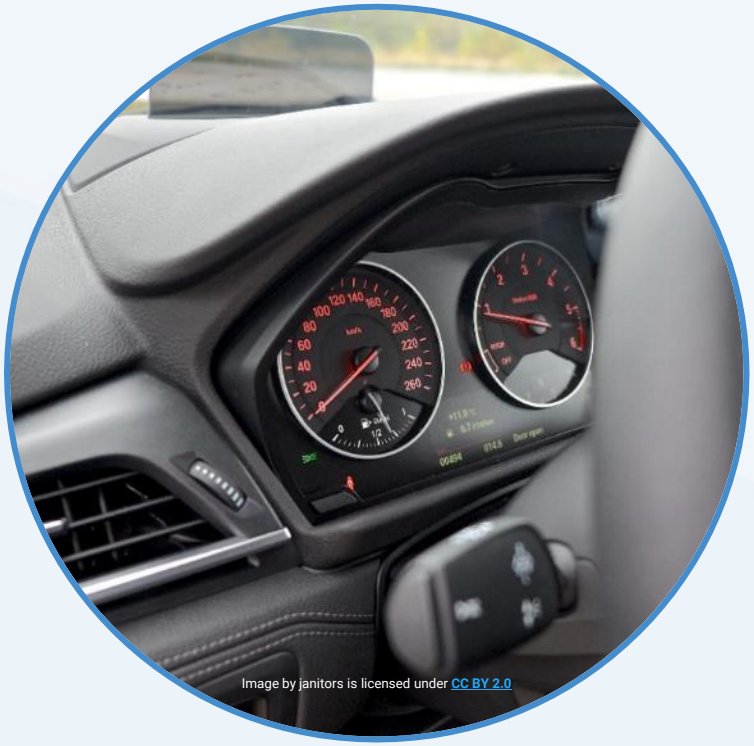

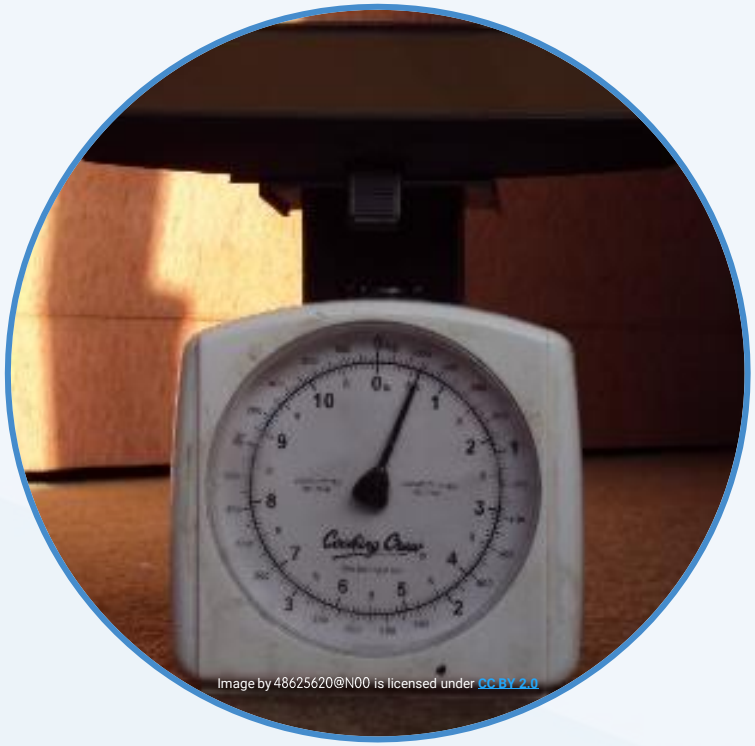

A circular scale is just like a number line that has been curved round.

twinkl.com

Reading Scales

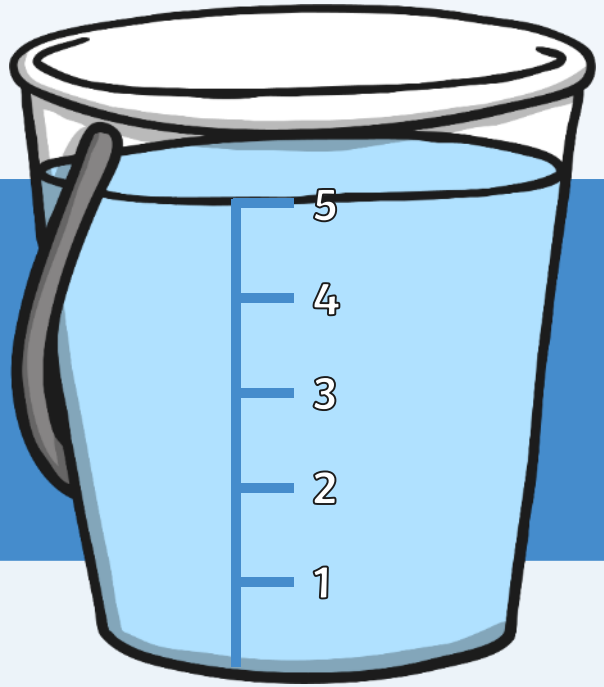

Find zero

Look at the numbers

Do the numbers go up in ones?

This one is straightforward because all the lines are numbered.

How much water is in the bucket?

twinkl.com

Reading Scales

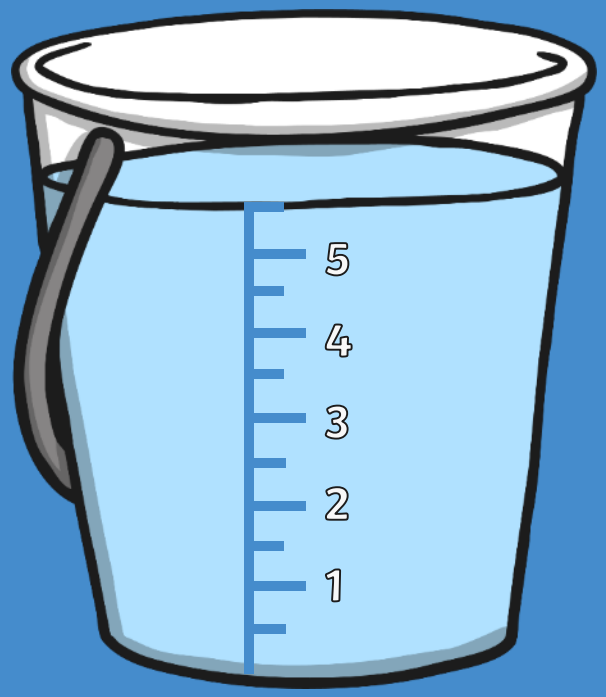

Find zero

Look at the numbers

Do the numbers go up in ones?

Are there any extra lines between the numbers?

What do you think each extra line represents?

Test your theory by counting up the scale.

twinkl.com

Reading Scales

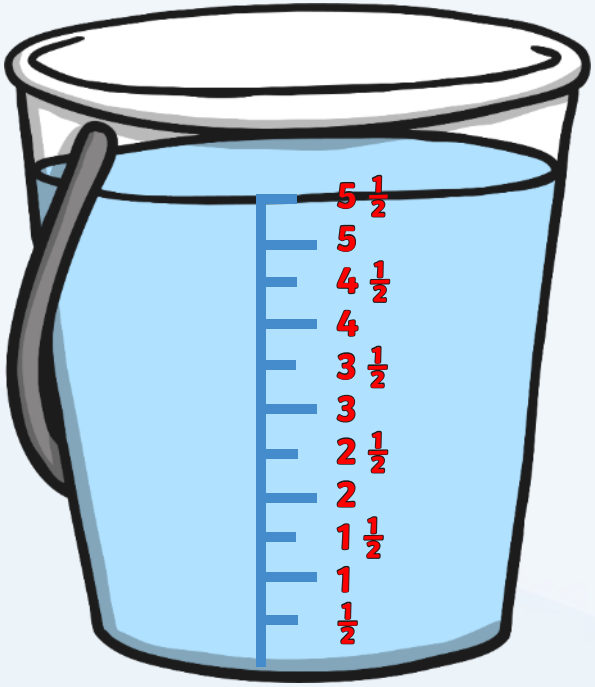

The scale goes up in $\frac{1}{2}$ litres, we have tested it by counting up.

How much water is in the bucket?

twinkl.com

Keep Using The Tips...

Find zero

Look at the numbers – what do they go up in?

Are there any extra lines between the numbers?

What do you think they represent?

Test your theory by counting between the numbers

twinkl.com

What About This One?

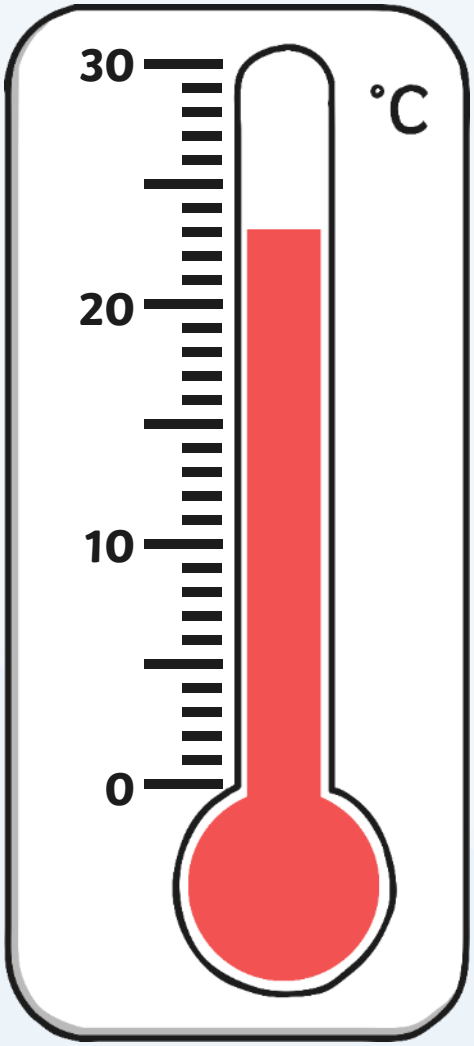

What is the temperature today?

23°C

twinkl.com

What Is the Same and What Is Different about These Scales?

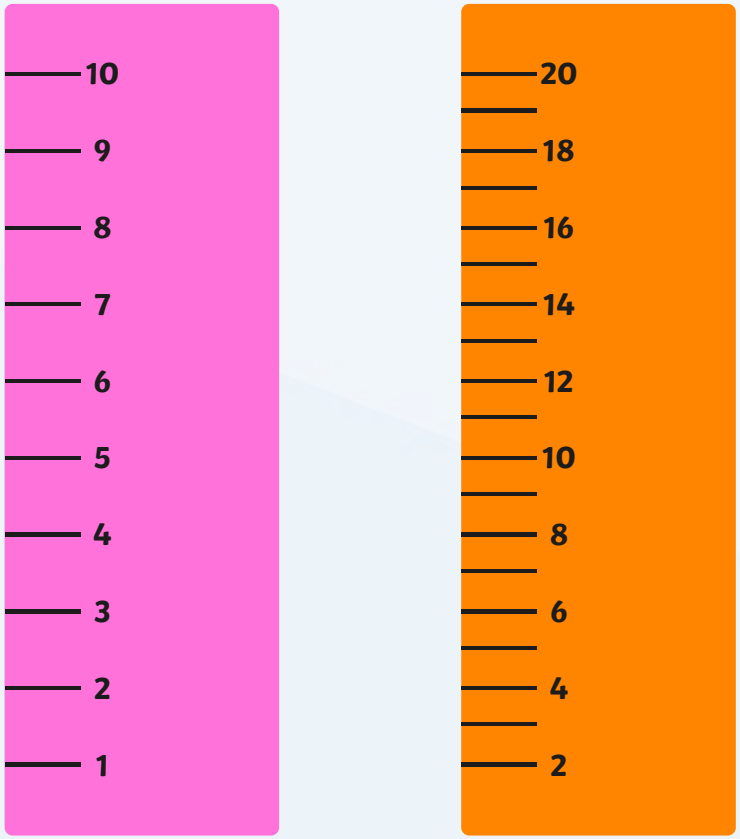

twinkl.com

What Is the Same and What Is Different about These Scales?

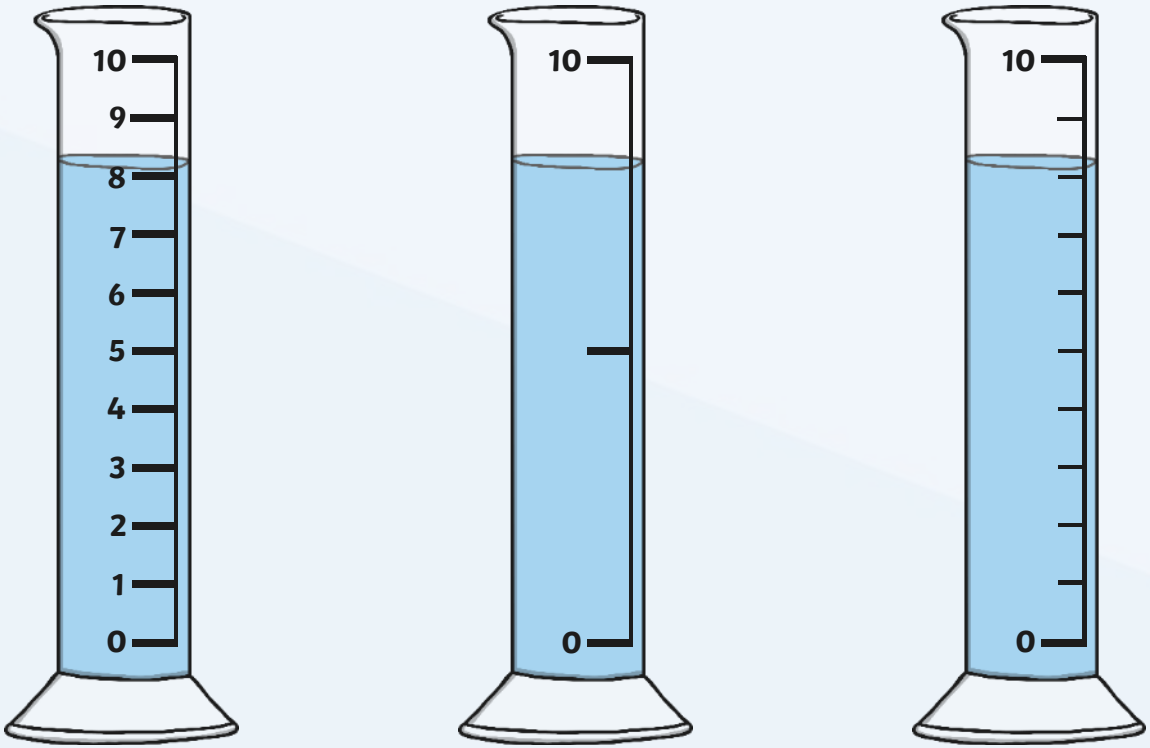

twinkl.com

What Is the Same and What Is Different about These Scales?

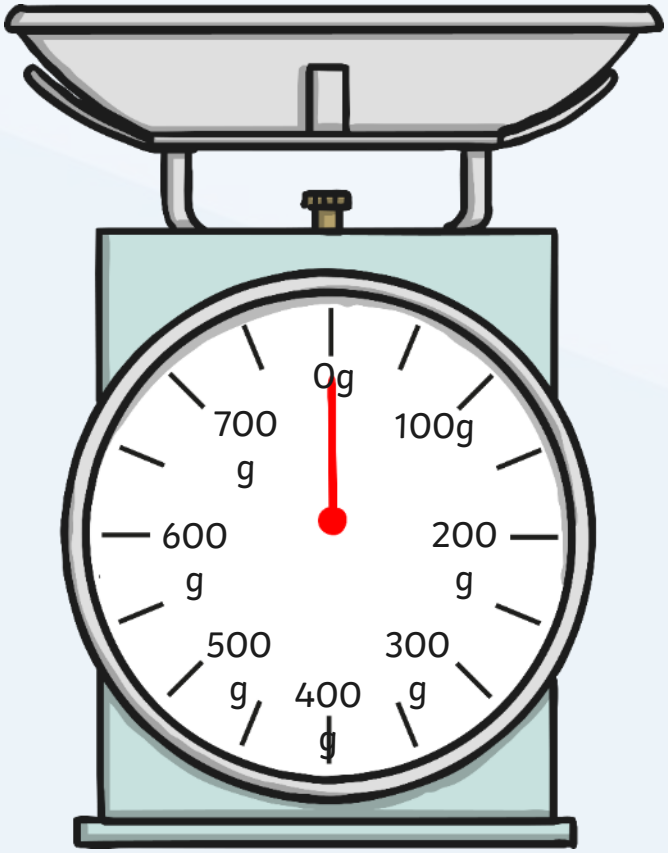

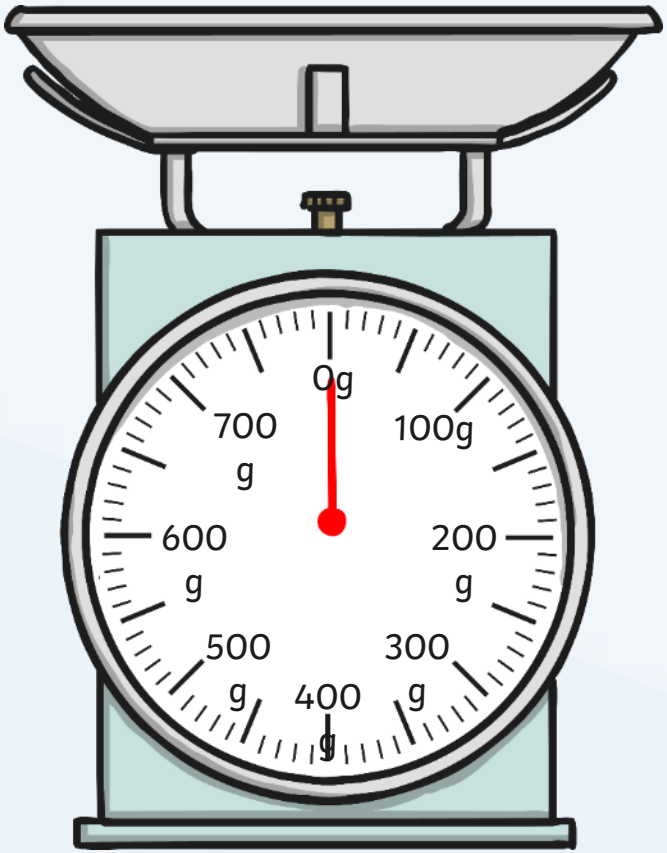

twinkl.com

What Is the Same and What Is Different about These Scales?

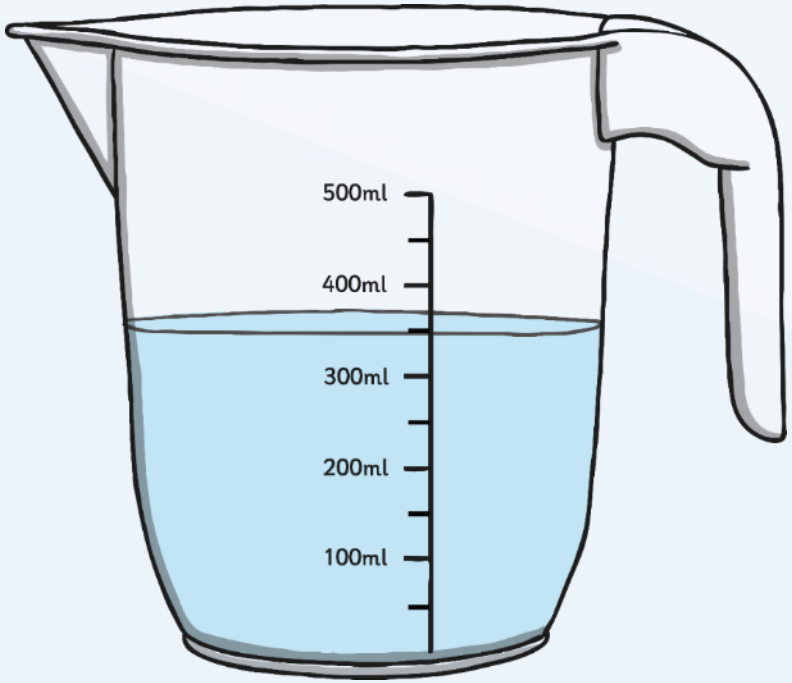

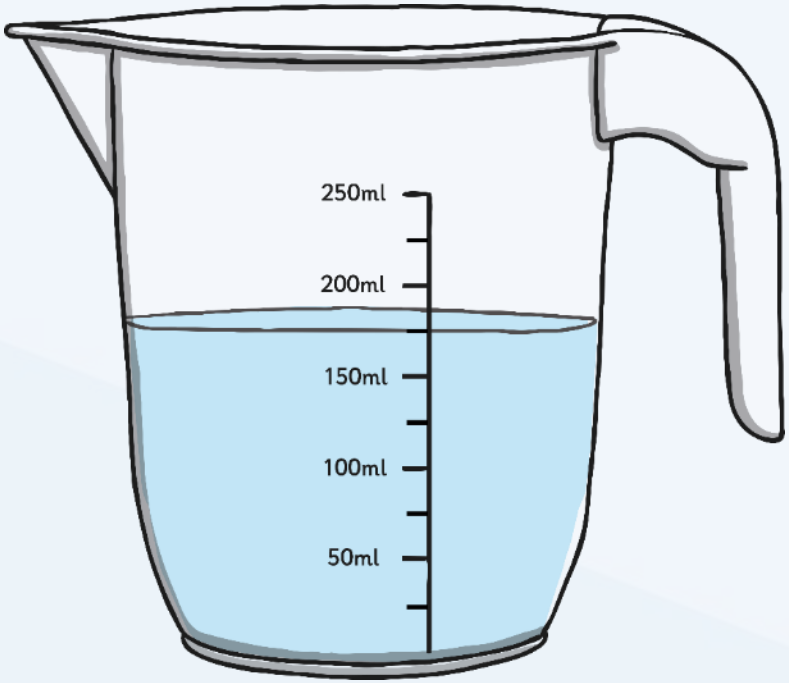

twinkl.com

twinkl

twinkl
Quality Standard
Approved